2

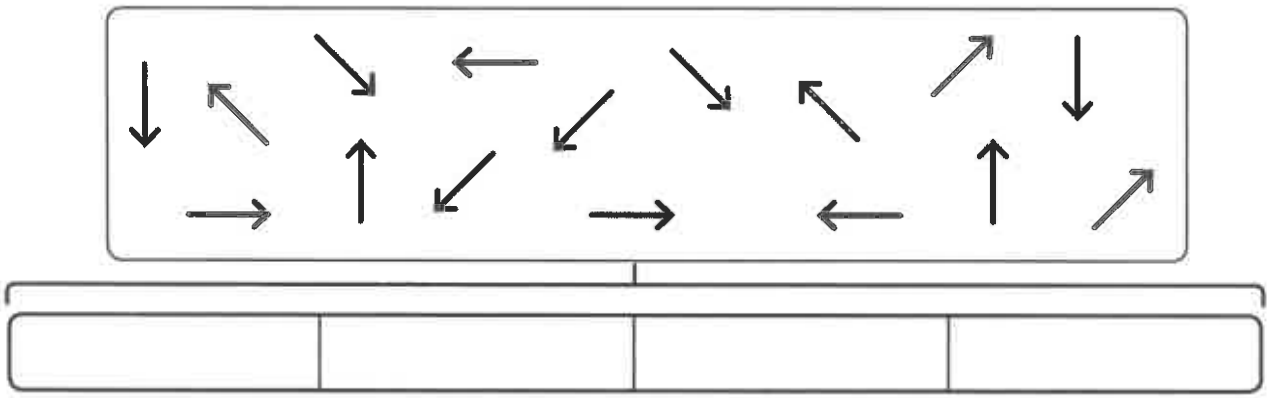

There is an equal number of arrows on four paths.

How many arrows are on each path?

☐ ÷ ☐ = ☐

Each path has ☐ arrows.

3

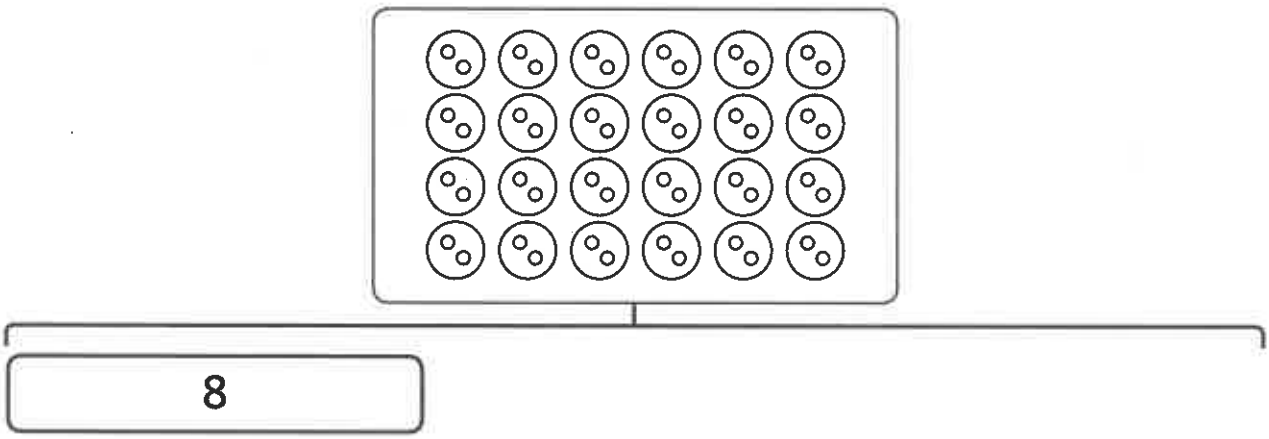

These buttons are put into bags of 8.

How many bags are needed?

☐ ○ ☐ = ☐

☐ bags are needed.