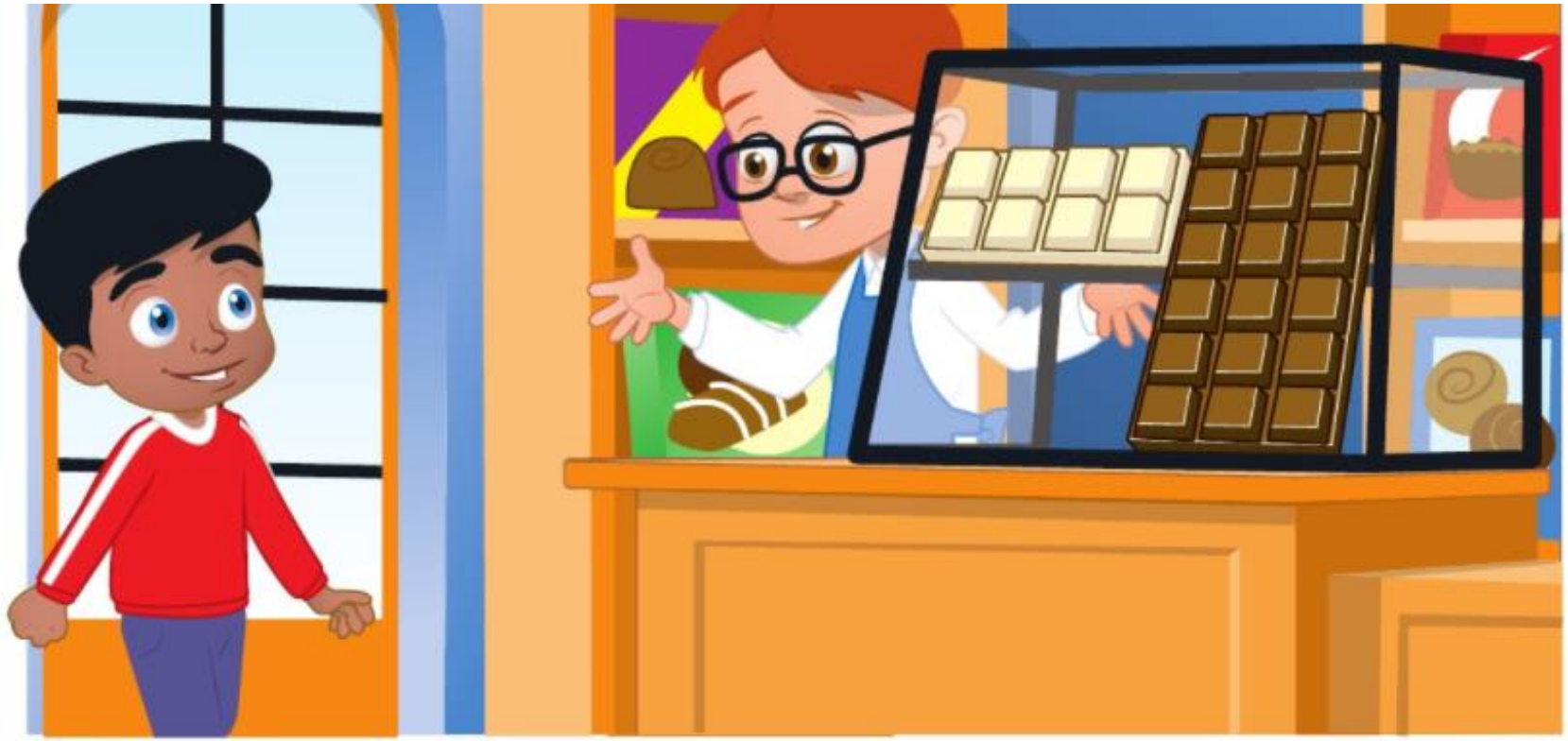

1 **a)** How many pieces of white chocolate are there?

b) How many pieces of dark chocolate are there?

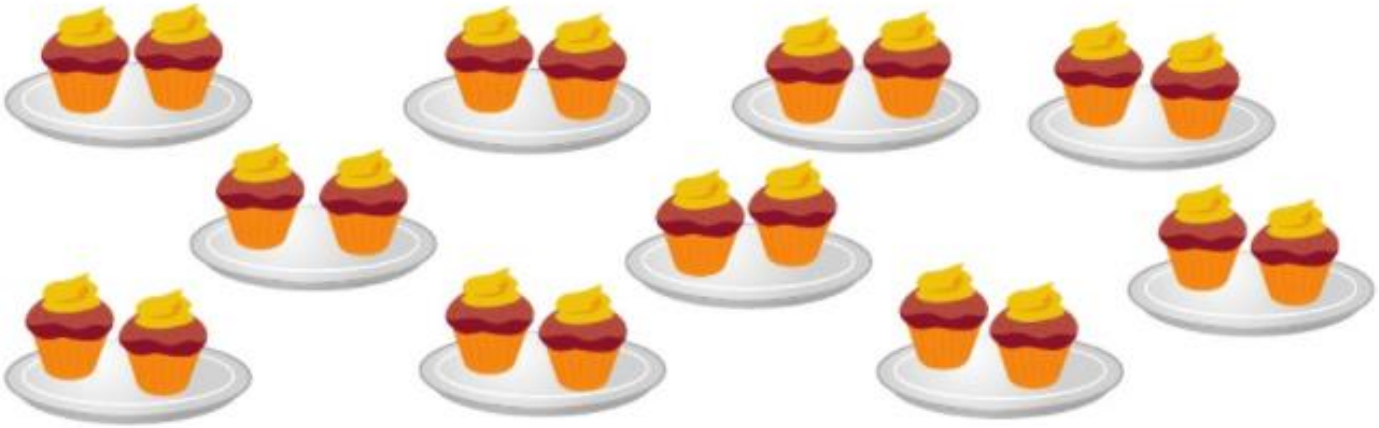

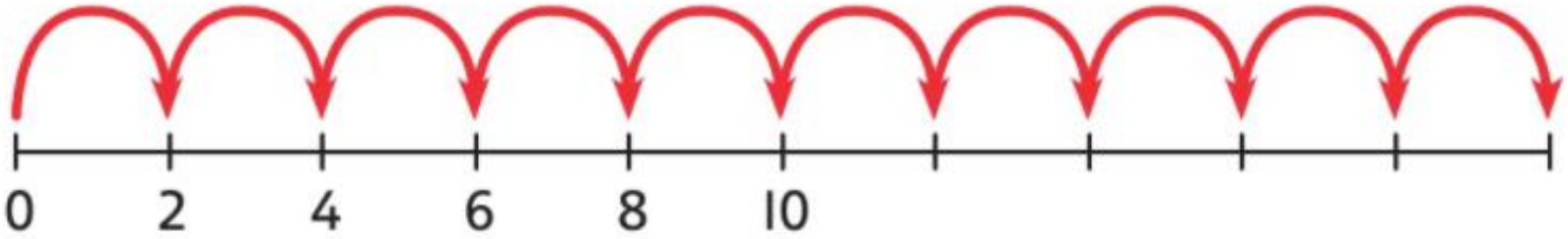

1 How many muffins are there?

2 + 2 + 2 + 2 + 2 + 2 + 2 + 2 + 2 + 2 = ☐

10 × 2 = ☐

2

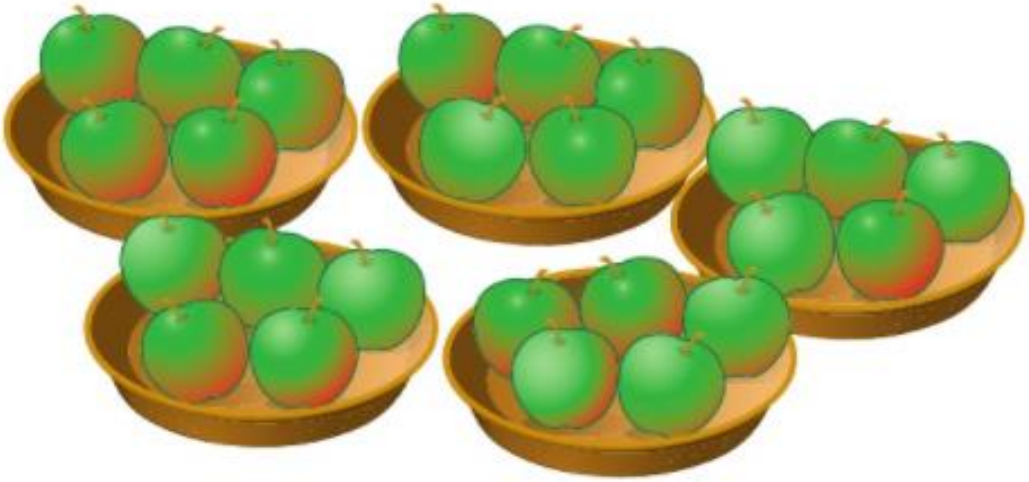

How many apples are there in total?

0

5 + 5 + 5 + 5 + 5 = ☐

5 × 5 = ☐

What does each 5 represent?